Equivalent Proportions

STUDENT BOOKLET

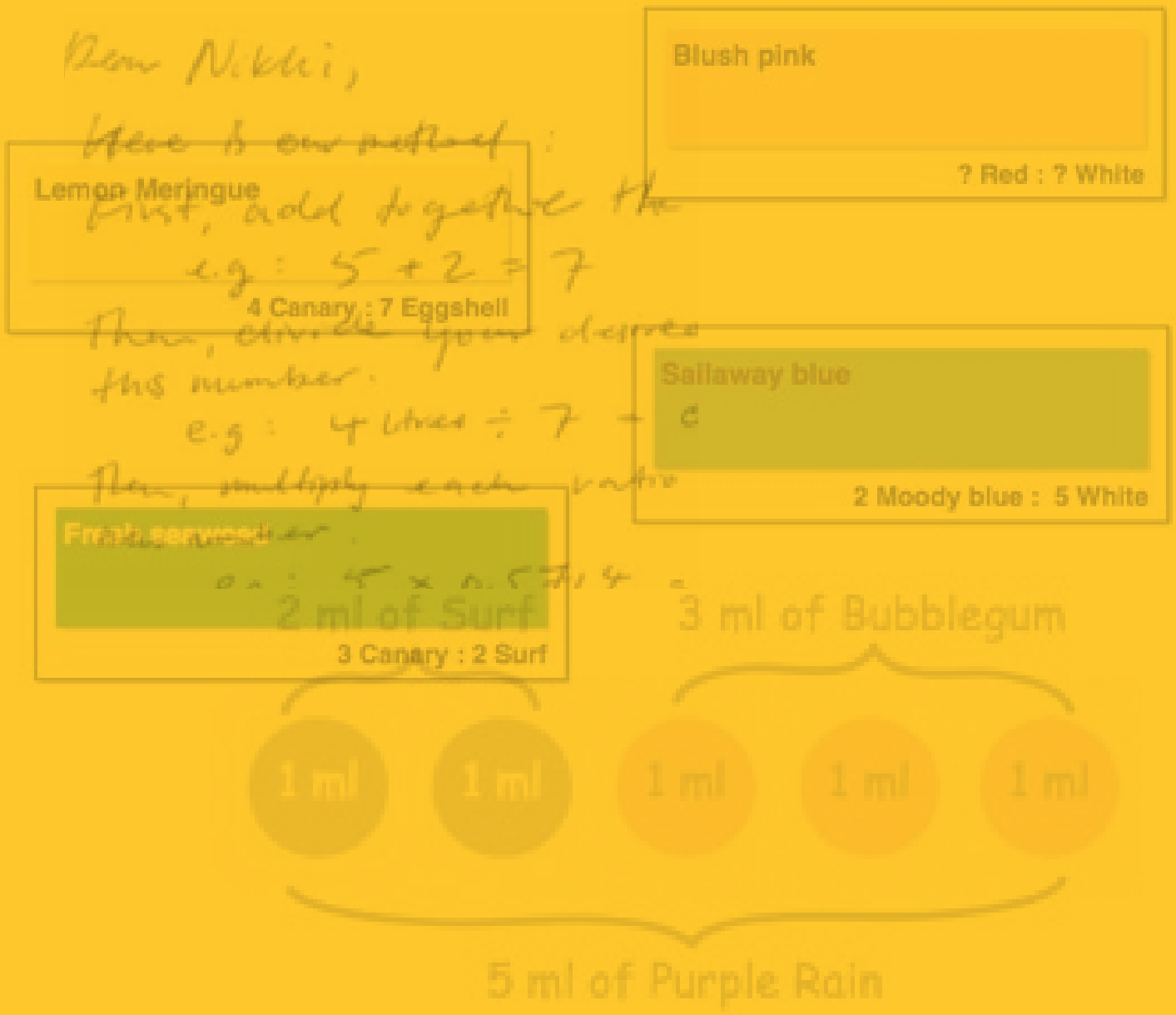

By Caroline Yoon, Nikki Sullivan and Anne Patel

The LEMMA series:
Learning Encounters with
Meta-Mathematical Activities

NZCER
NEW ZEALAND COUNCIL FOR
EDUCATIONAL RESEARCH

NZCER Press
New Zealand Council for Educational Research
PO Box 3237
Wellington
New Zealand

© By Caroline Yoon, Nikki Sullivan and Anne Patel, 2016

ISBN 978-1-927231-82-1

This book is not a photocopiable master.
No part of the publication may be copied, stored or communicated in any form by any means (paper or digital), including recording or storing in an electronic retrieval system, without the written permission of the publisher. Education institutions that hold a current licence with Copyright Licensing New Zealand may copy from this book in strict accordance with the terms of the CLNZ Licence.

A catalogue record for this book is available from the National Library of New Zealand

Designed by Cluster Creative, Wellington

Printed by About Print, Wellington

Contents

Warm-up task	2
Task 1: The Rothko problem	4
Task 2: Two strategies using counters	5
Task 3: Ratios and fractions	8
Task 4: Method, solution and example	11
Task 5: Generalising a method	13
Task 6: An alternative method	15
Task 7: The recording contract (formative assessement)	17

Warm-up task

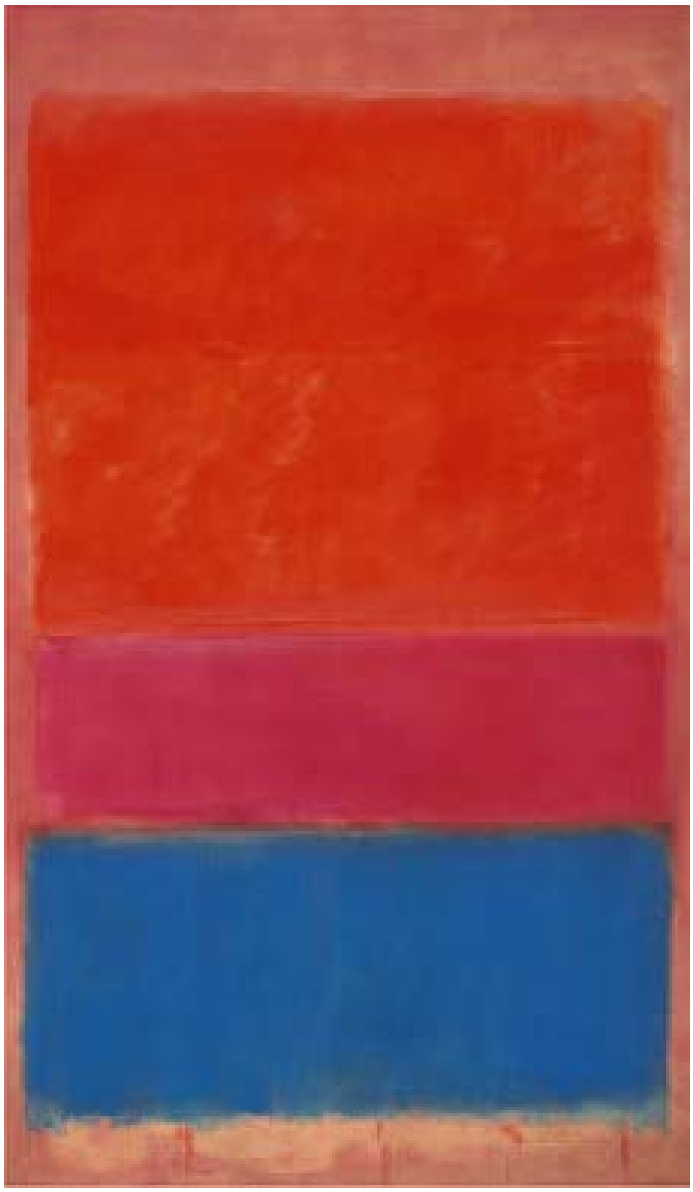

What is this painting worth?

View the Rothko powerpoint to find out how much someone paid for it.

THE USE OF PHOTOCOPIED TEST MATERIAL IS A BREACH OF COPYRIGHT COPYRIGHT © NZCER NZCER

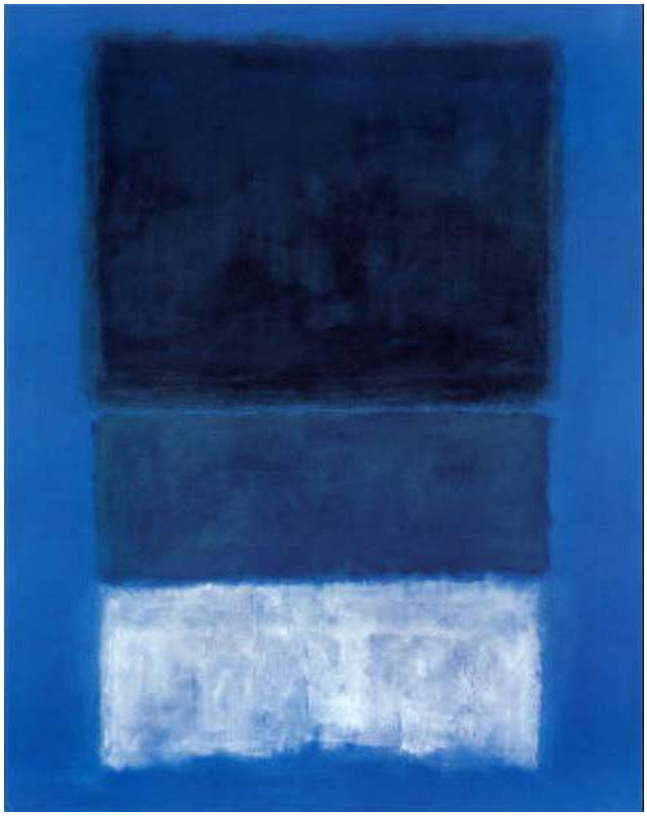

15-year-old Nikki Lim loves Rothko's paintings, but can't afford to buy one.

Being an enterprising and artistic teenager, she decides to create one in a similar style by painting large blocks of colour directly onto her bedroom wall.

Nikki finds a can of Moody Blue paint and a can of White paint in her garage.

She decides to mix Moody Blue and White to make a light shade of blue called Sail Away Blue, which she saw in a catalogue but cannot afford to buy.

1.

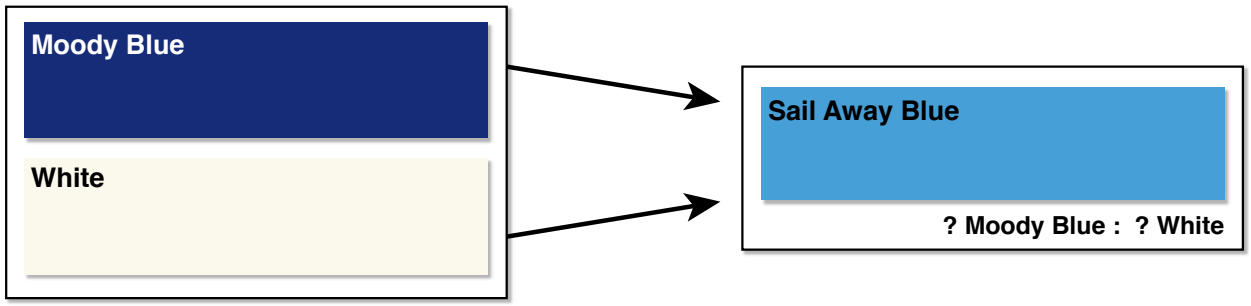

How much *Moody Blue* and *White* paint do you think go into *Sail Away Blue*? Discuss with your group and write down your group's prediction as a ratio *Moody Blue* paint *: White* paint

(a) Albert guessed **half** *Moody Blue* and **half** *White*. Write this as a ratio.

(b) Hilary guessed $\frac{2}{3}$ *Moody Blue* and $\frac{1}{3}$ *White*. Write this as a ratio.

(c) Liam guessed **60%** *Moody Blue* and **40%** *White*. Write this as a ratio.

NZCER COPYRIGHT © NZCER THE USE OF PHOTOCOPIED TEST MATERIAL IS A BREACH OF COPYRIGHT

Task 1: The Rothko problem

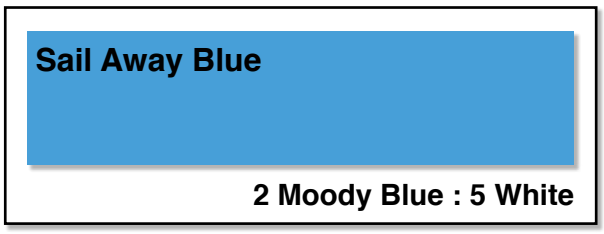

Nikki needs to make 4 litres of *Sail Away Blue* paint for her Rothko mural.

Nikki needs your help!

Create a method for figuring out how much *Moody Blue* paint and *White* paint Nikki needs to mix together to make 4 litres of *Sail Away Blue*.

Write a letter to Nikki, describing your method. Explain how she can use your method to make **any amount** of *Sail Away Blue* in the future. Also, describe how Nikki can adapt your method to make any amount of any other colour with different proportions, in case she changes her mind.

THE USE OF PHOTOCOPIED TEST MATERIAL IS A BREACH OF COPYRIGHT COPYRIGHT © NZCER NZCER